Shape Sequences

Work out what the missing shape is in the following sequences.

E.g.

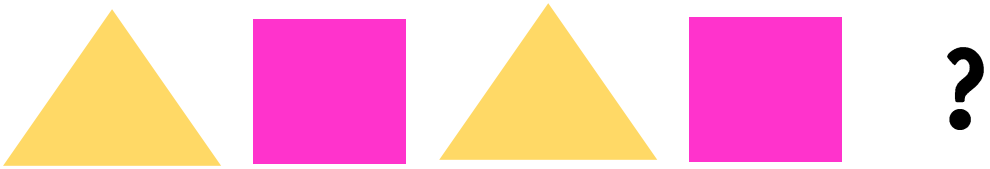

?

= The pattern is going triangle to square, which makes the next shape a triangle.

Handy reminder: All of these are repeating sequences, so look carefully at the order that the shapes are in.

Now try these examples:

1)

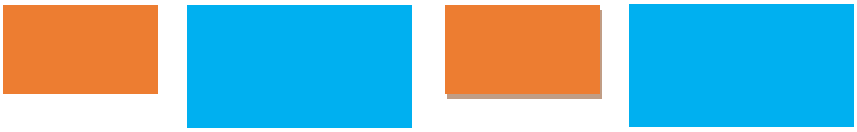

?

2)

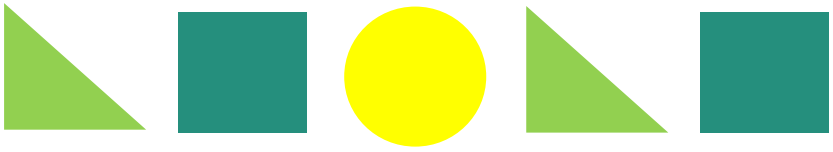

?

3)

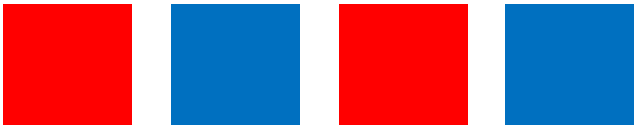

?

© Maths Star 2014

4)

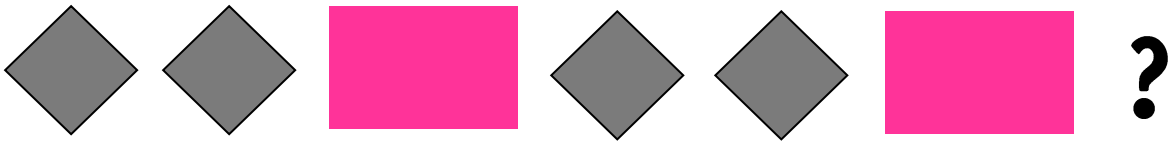

5)

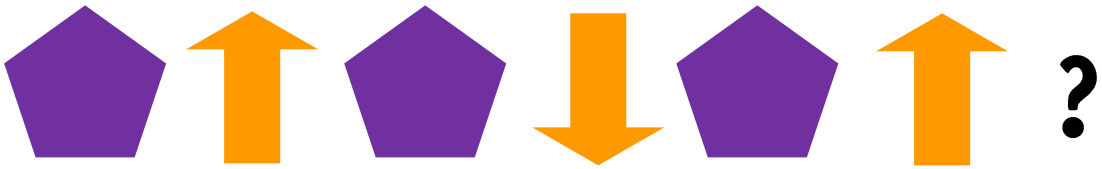

6)

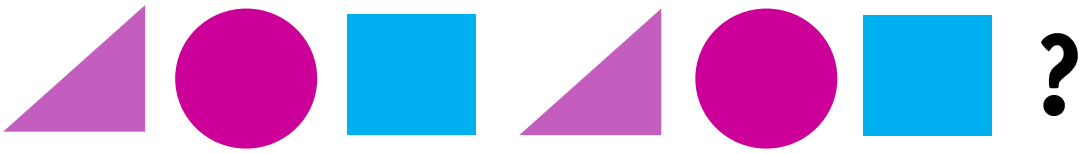

© Maths Star 2014