mathsstar
the home of maths

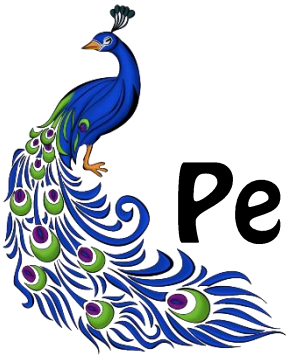

Peacock's Favourite Numbers

Each peacock has a favourite number, hidden amongst the other numbers. For each peacock cross out the numbers that fit the clues and the number that is left will be the peacock's favourite number. Write the number in the box under the peacock.

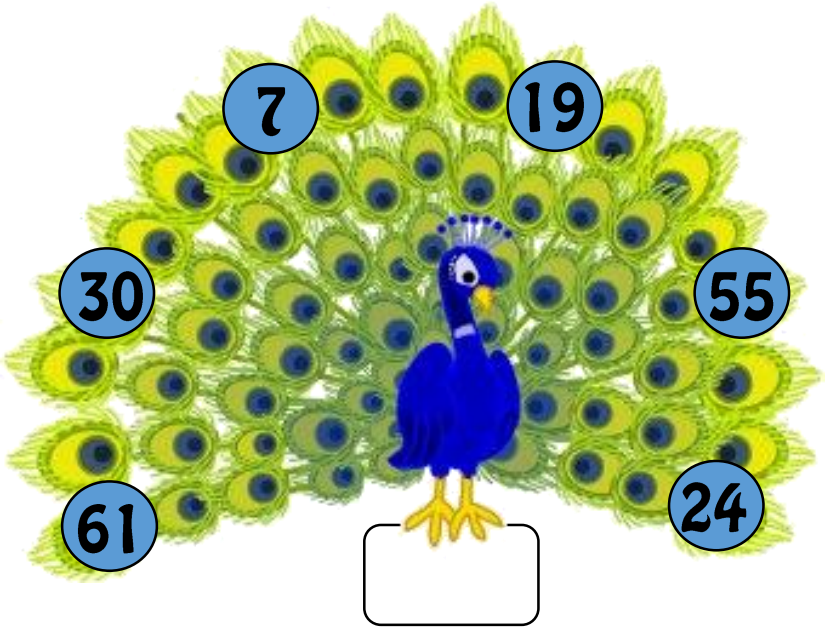

This peacock doesn't like:

- Even numbers
- Numbers larger than 57
- Multiples of 5
- One digit numbers

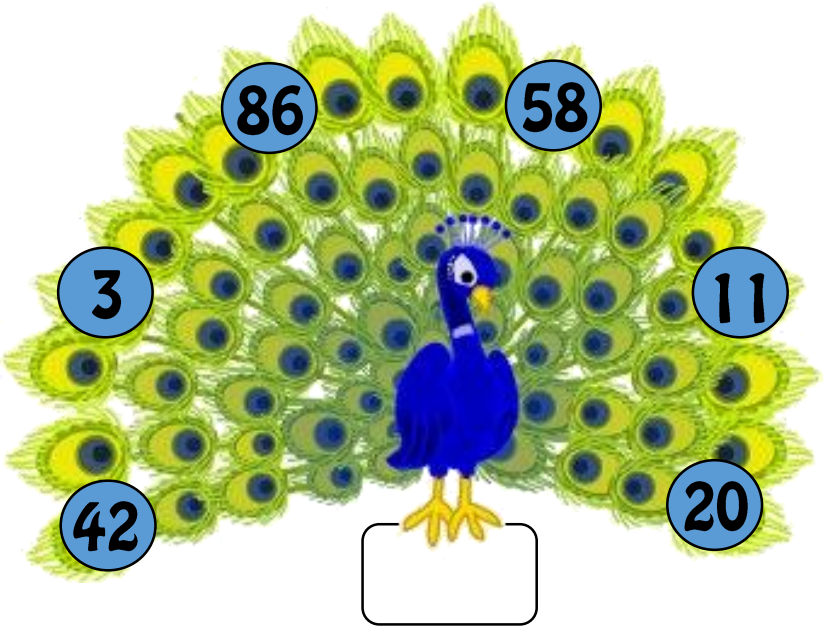

This peacock doesn't like:

- Odd numbers
- Numbers smaller than 38
- Numbers between 44 and 64

© Maths Star 2014

mathsstar
the home of maths

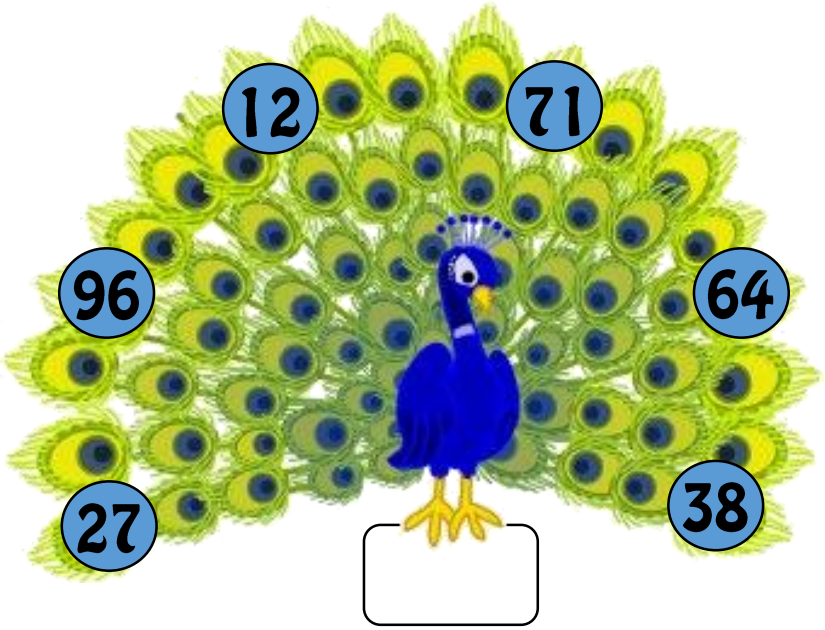

This peacock doesn't like:

- Numbers that contain 7 and 3
- Multiples of 12
- Numbers larger than 96

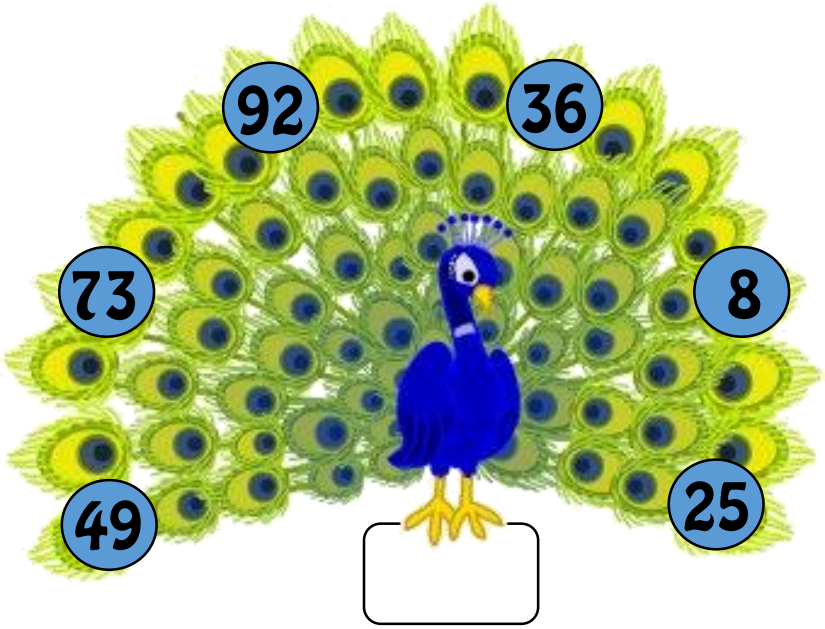

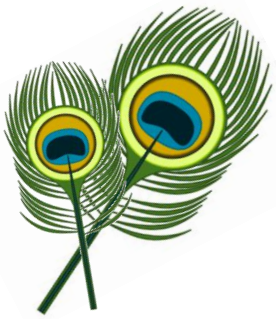

This peacock doesn't like:

- Even numbers
- Numbers smaller than 46
- Square Numbers

© Maths Star 2014