mathsstar
the home of maths

Dino Pairs

Dinosaurs are everywhere! We're going to count them in two's, fives and tens.

Two's

These dinosaurs are in twos, how many can you count?

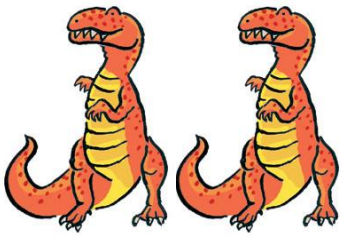

2

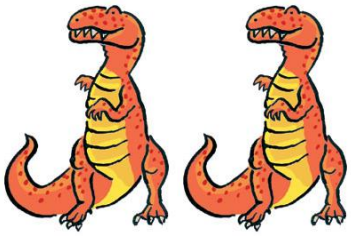

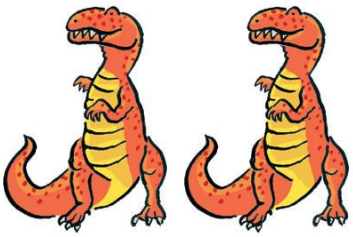

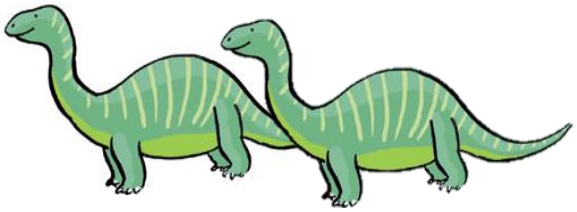

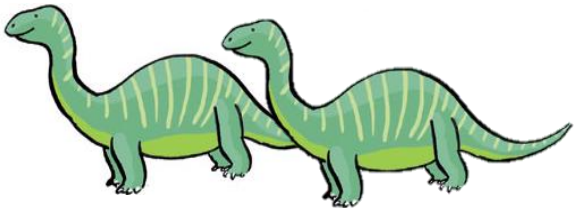

10

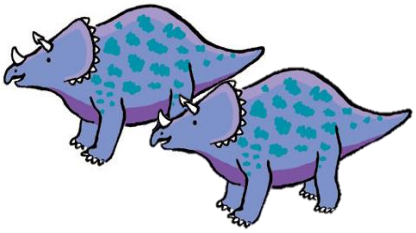

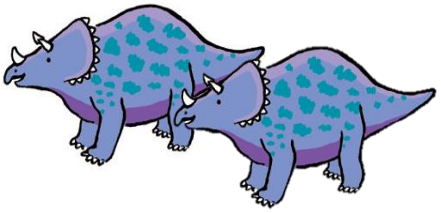

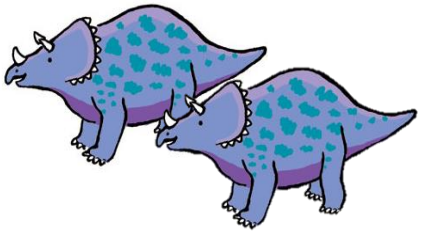

© Maths Star 2014

mathsstar
the home of maths

Five's

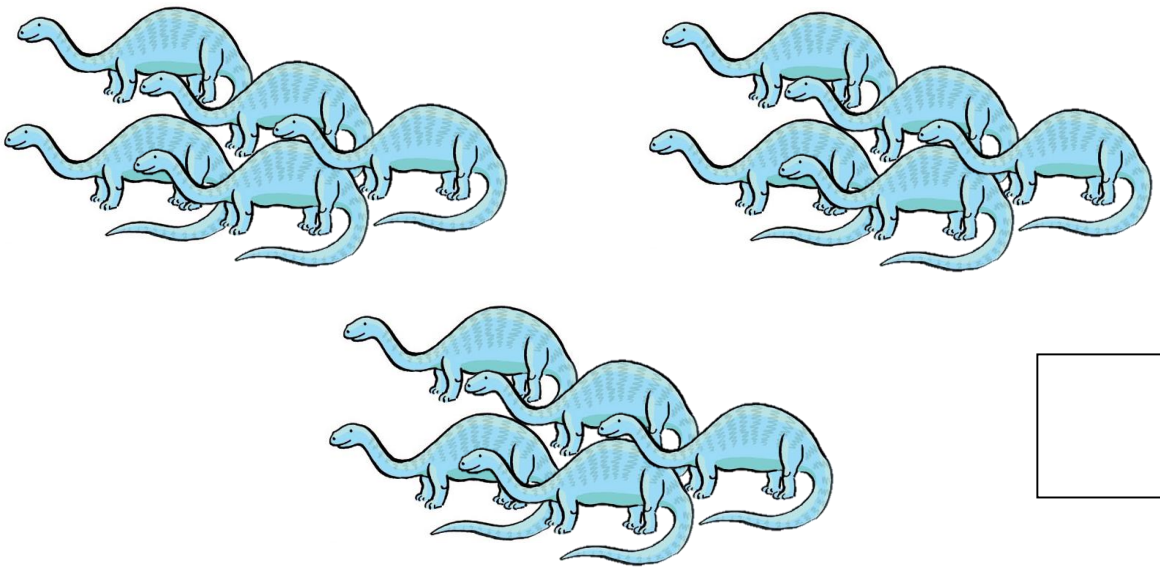

How many dinosaurs are there? Count by fives and write the answer in the box.

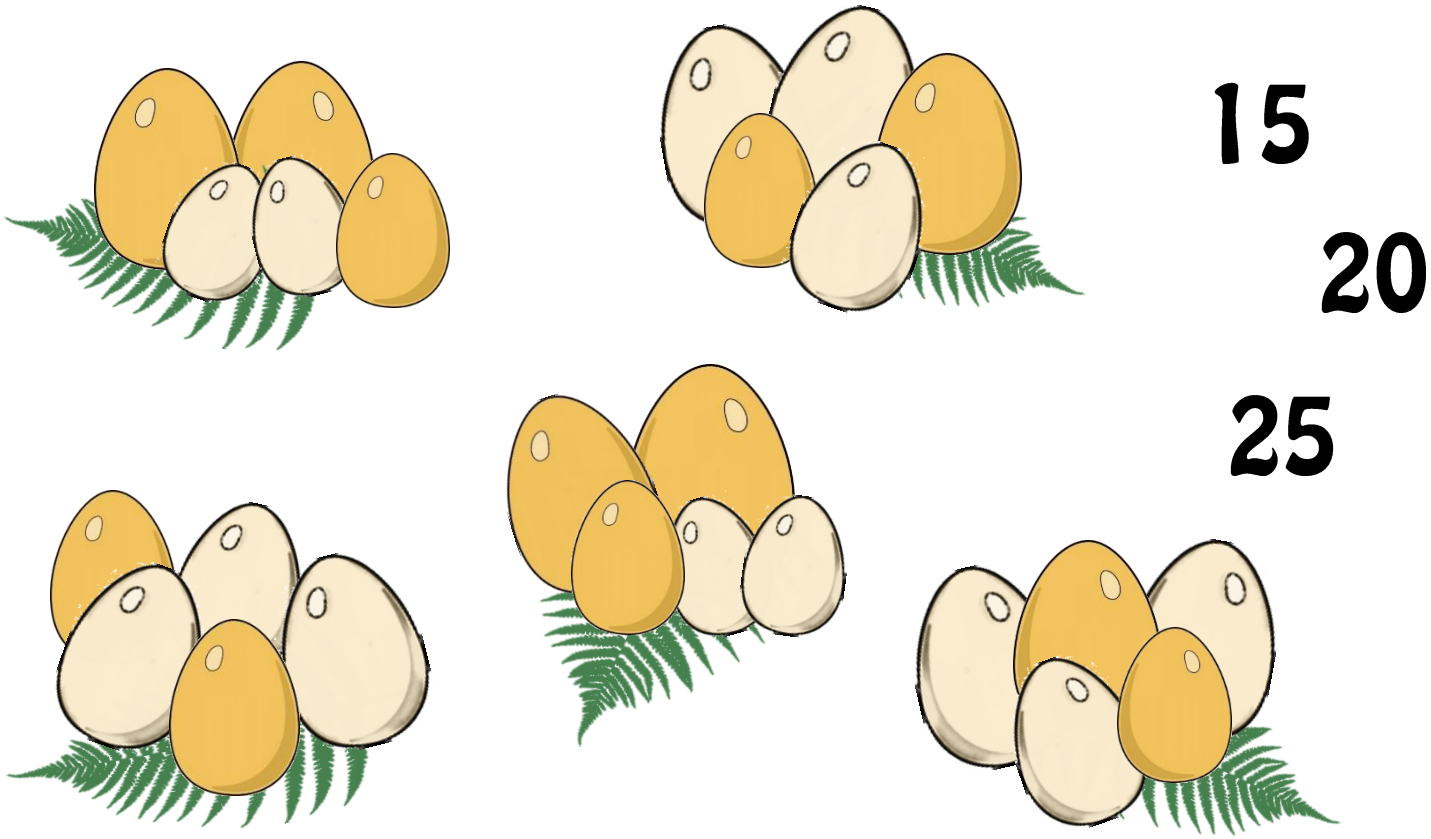

Now do the same with these dinosaur eggs. Circle the correct answer.

© Maths Star 2014

mathsstar
the home of maths

Ten's

Each group has ten dinosaurs in it. Count by tens and circle the total number of dinosaurs.

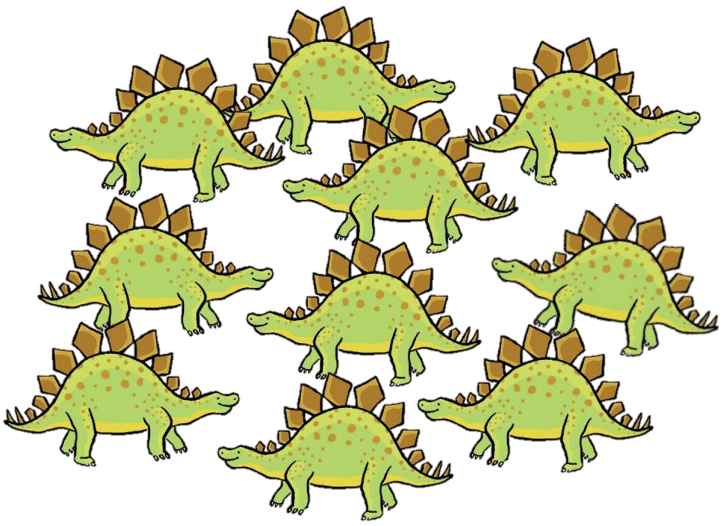

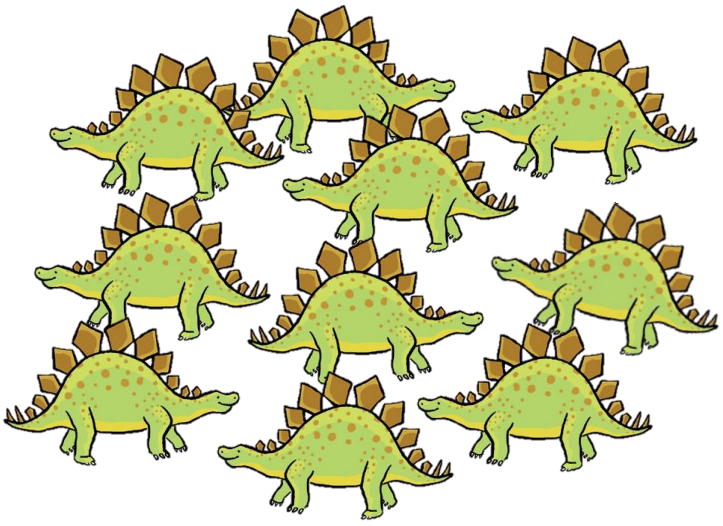

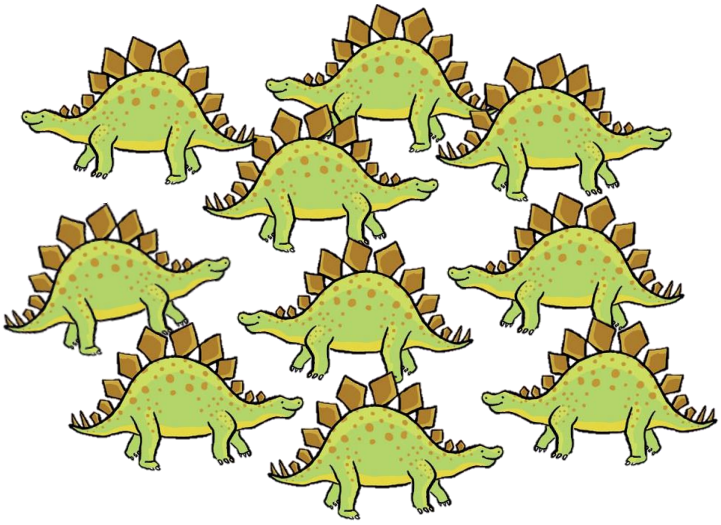

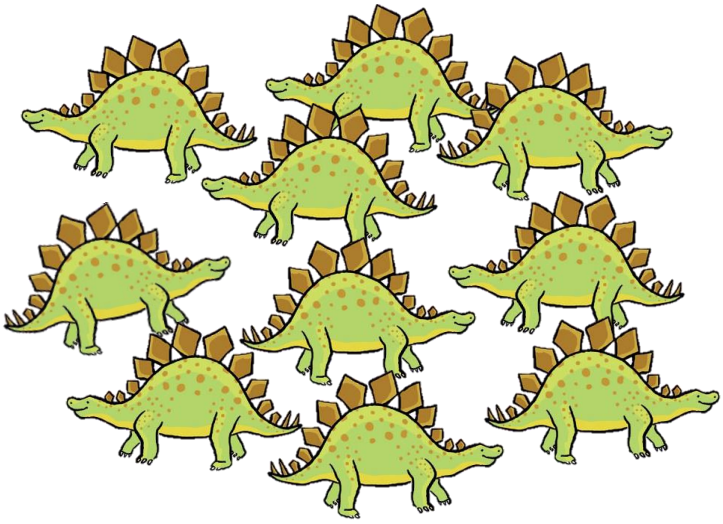

50 10 30 40 20

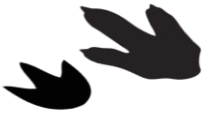

© Maths Star 2014